




Assignment 4: Write in the remaining notes of each natural minor scale. Practice also thinking of and naming relative major keys.



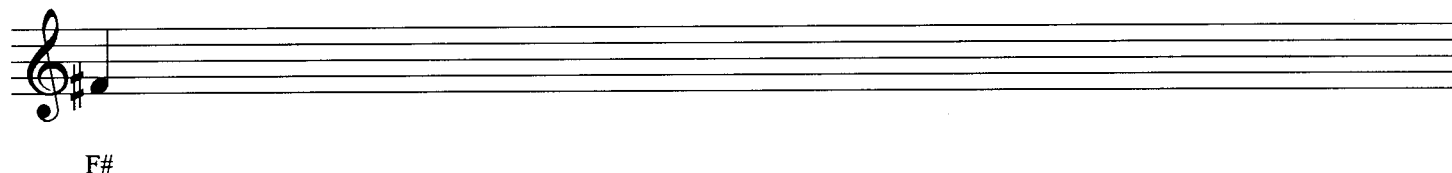
A musical staff in treble clef showing the first eight notes of a natural minor scale: A, B, C, D, E, F, G, and A. Each note is a quarter note.



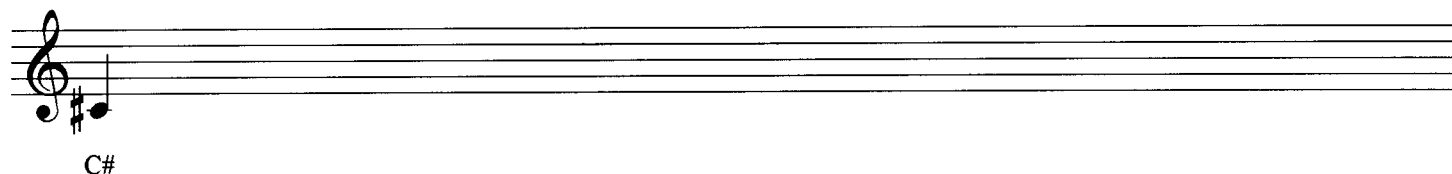
A musical staff in treble clef showing the note E, a quarter note.




A musical staff in treble clef showing the note B, a quarter note.




A musical staff in treble clef with a key signature of one sharp (F#). It shows the note F#, a quarter note.



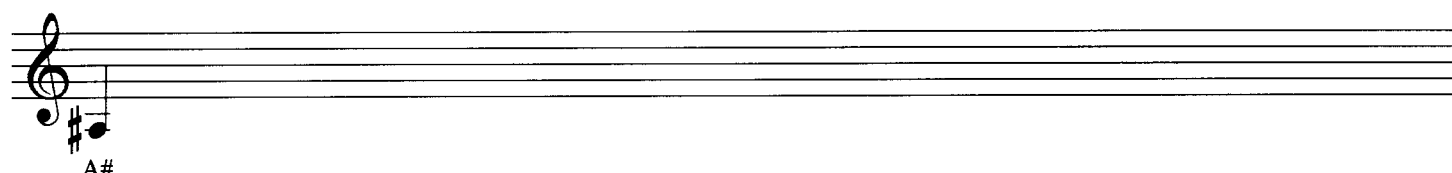
A musical staff in treble clef with a key signature of two sharps (C# and F#). It shows the note C#, a quarter note.



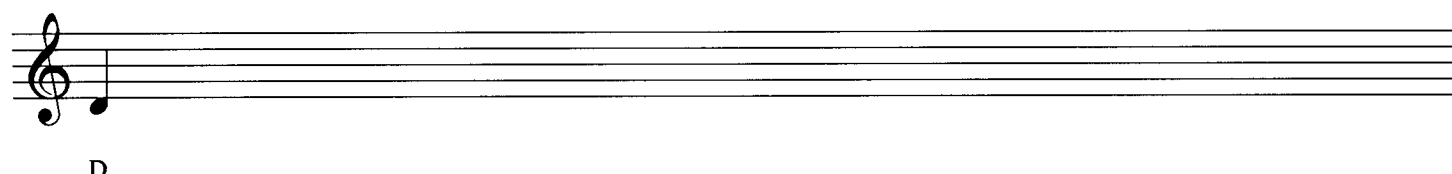
A musical staff in treble clef with a key signature of three sharps (F#, C#, and G#). It shows the note G#, a quarter note.



A musical staff in treble clef with a key signature of four sharps (F#, C#, G#, and D#). It shows the note D#, a quarter note.



A musical staff in treble clef with a key signature of five sharps (F#, C#, G#, D#, and A#). It shows the note A#, a quarter note.



A musical staff in treble clef showing the note D, a quarter note.